4.2 - Graphing Polynomial Functions Worksheet

Function to graph	Sketch of graph
$h(x) = -2x^4 + 3x^3$	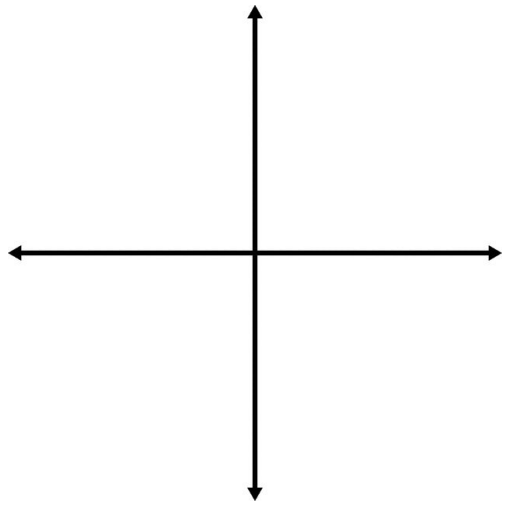
$f(x) = 2x^3 + x^2 - 8x - 4$	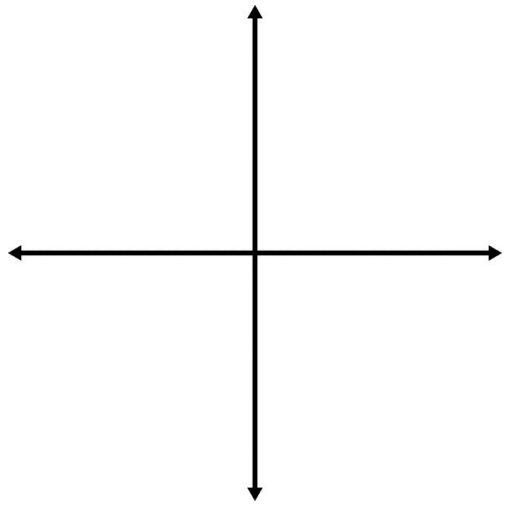
$g(x) = x^4 - 7x^3 + 12x^2 + 4x - 16$	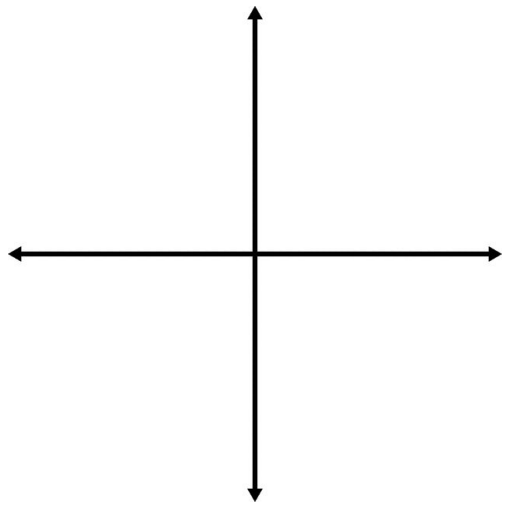

4.2 - Graphing Polynomial Functions Worksheet

Function to graph	Sketch of graph
$h(x) = x^3 - 4x^2$	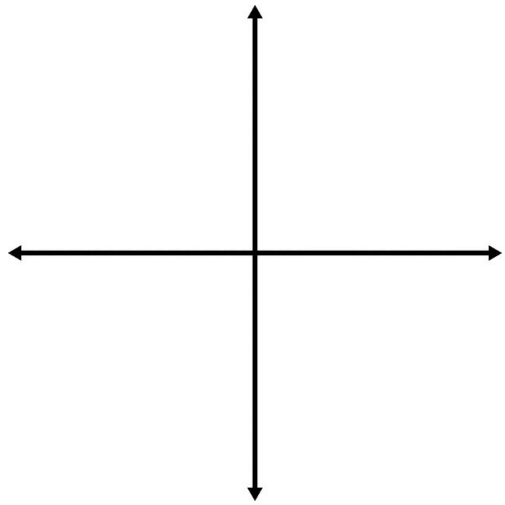
$f(x) = x^5 - 3x^3 + 2$	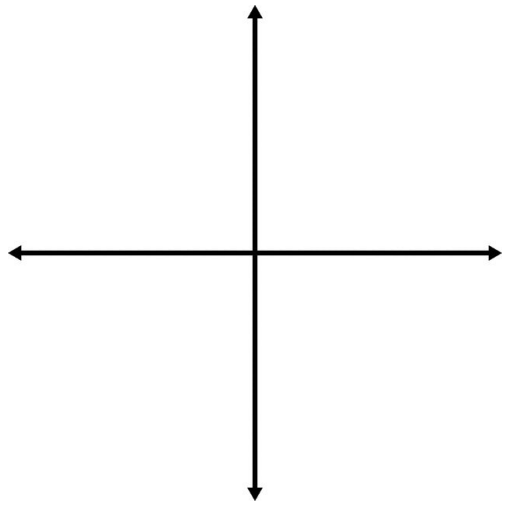
$g(x) = x^4 - 4x^3 + 3x^2 + 4x - 4$	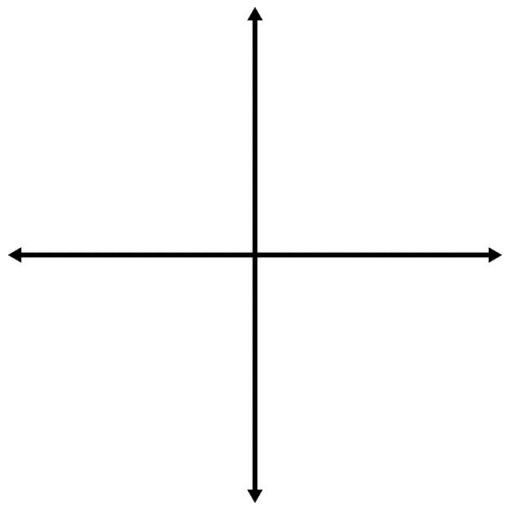